www.gceguide.com

UNIVERSITY OF CAMBRIDGE INTERNATIONAL EXAMINATIONS
General Certificate of Education Advanced Subsidiary Level and Advanced Level

GEOGRAPHY **9696/01**

Paper 1 Core Geography **May/June 2009**

INSERT

3 hours

READ THESE INSTRUCTIONS FIRST

This Insert contains all the Figures referred to in the questions.

This document consists of **6** printed pages and **2** blank pages.

IB09 06_9696_01_INSERT/3RP
© UCLES 2009

UNIVERSITY of CAMBRIDGE
International Examinations

https://xtremepape.rs/

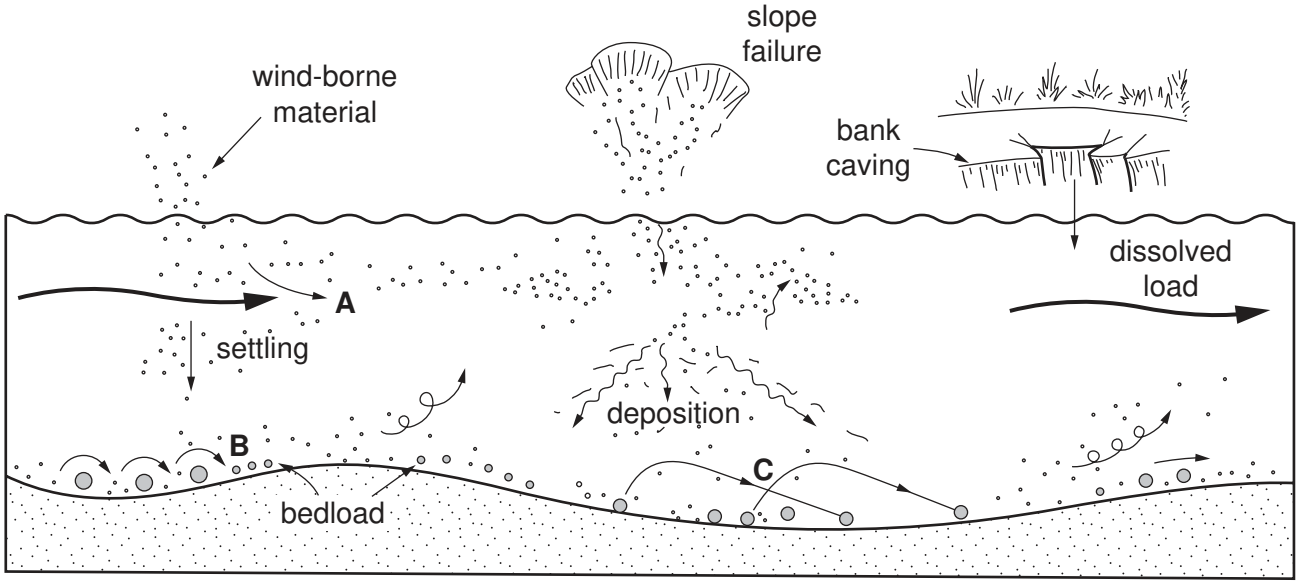

Fig. 1 for Question 1

Transportation of sediment within a river channel

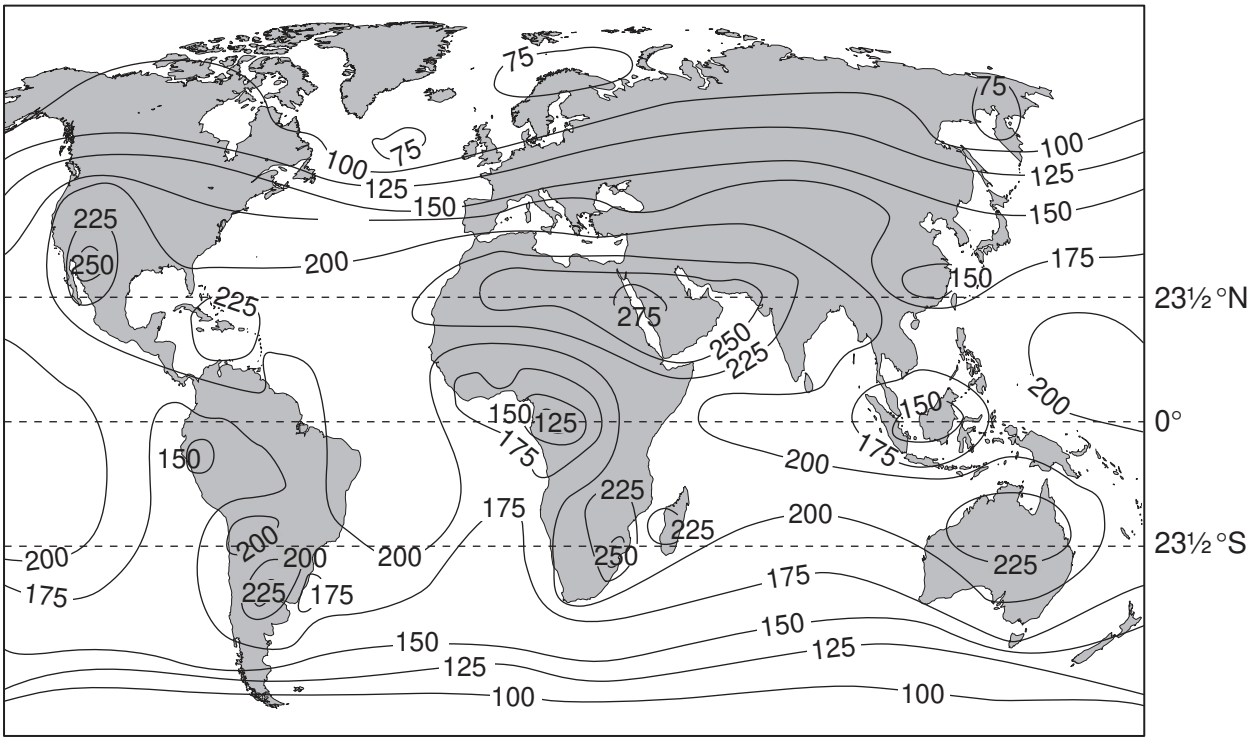

Fig. 2 for Question 2

Incoming solar radiation (insolation) at the earth's surface

The higher the insolation value, the greater the average annual solar radiation.
Insolation values as measured on a horizontal surface at ground level in watts / m^2.

https://xtremepape.rs/

CANDIDATE NAME	

CENTRE NUMBER						CANDIDATE NUMBER					

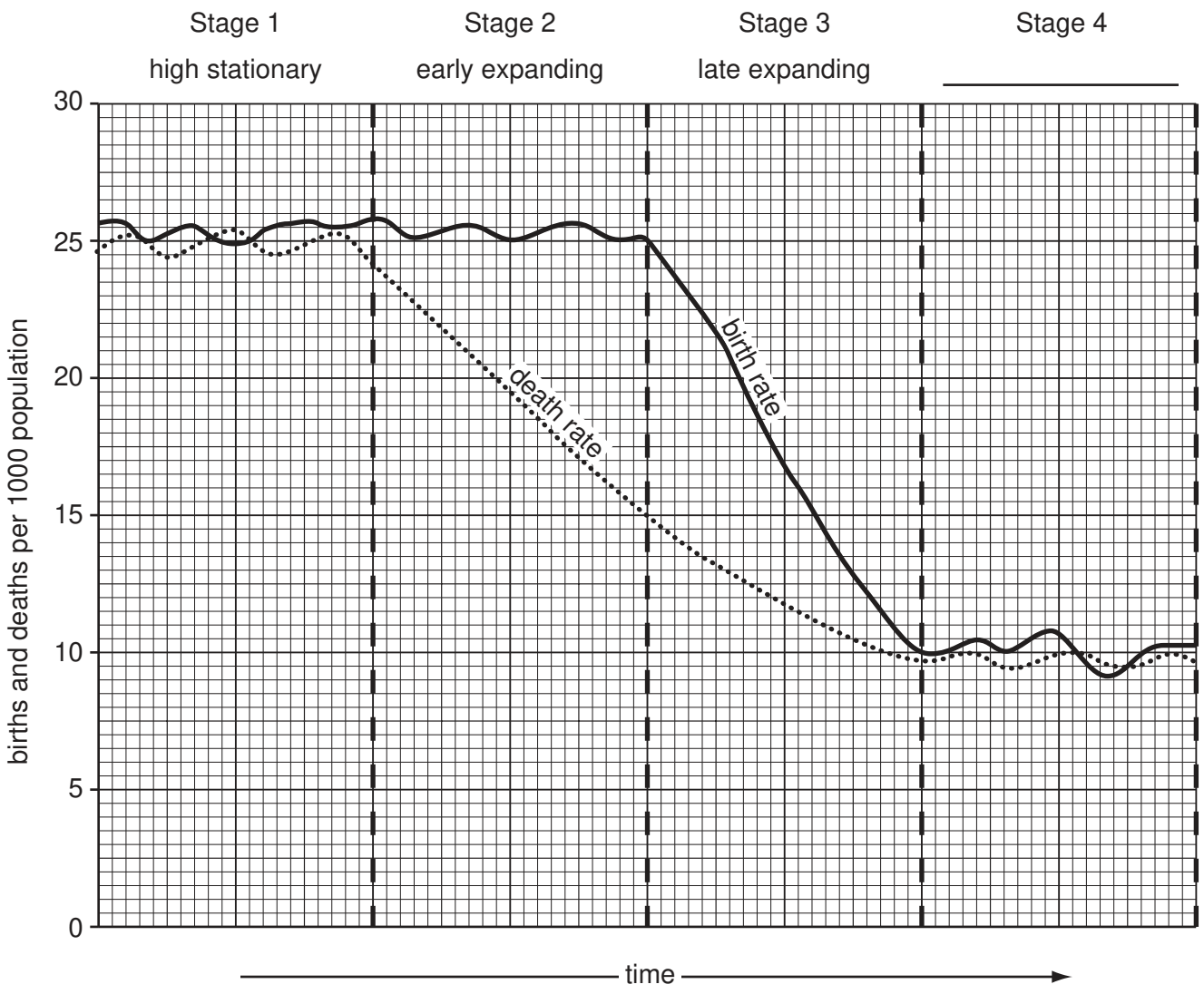

Fig. 3 for Question 3

The demographic transition model

https://xtremepape.rs/

BLANK PAGE

https://xtremepape.rs/

Fig. 4 for Question 4

Newspaper cutting about migrants to the UK granted citizenship

NEWS **THE TIMES** WEDNESDAY MAY 18 2005

140,000 new citizens

By Richard Ford
Home Correspondent

A RECORD number of migrants were given a British passport in 2004 bringing the overall number given citizenship since 1997 to more than 700,000.

Tony McNulty, the Immigration Minister, said: "The citizenship figures show that many people who have settled in the UK want to make a commitment to UK society."

AREA OF PREVIOUS NATIONALITY

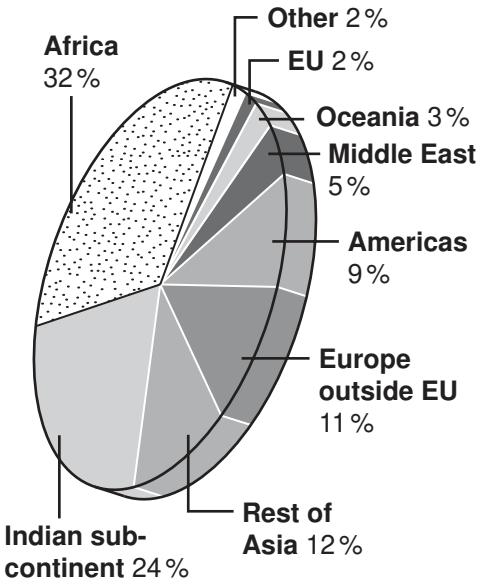

AGE OF PEOPLE GRANTED CITIZENSHIP

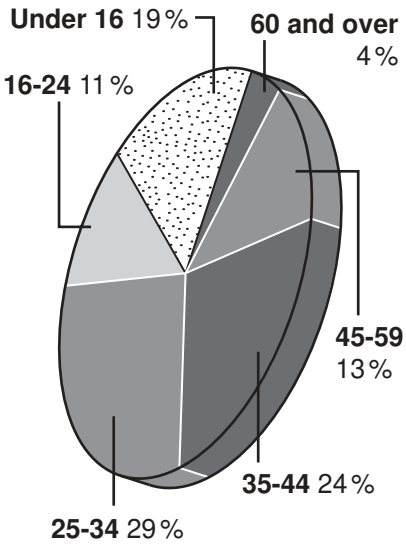

https://xtremepape.rs/

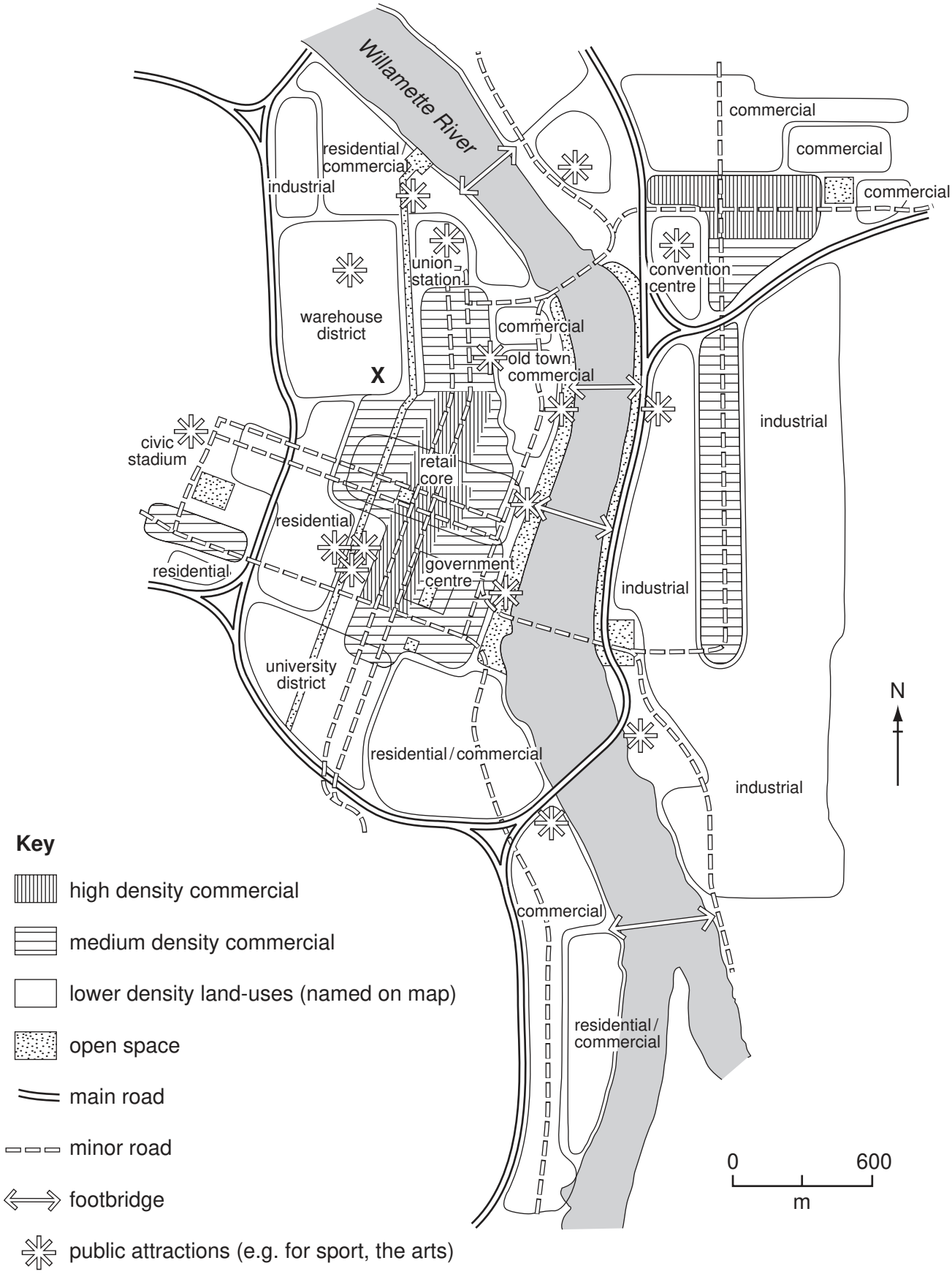

Fig. 5 for Question 5

Planned layout of the central area of Portland, Oregon, USA

© UCLES 2009

https://xtremepape.rs/

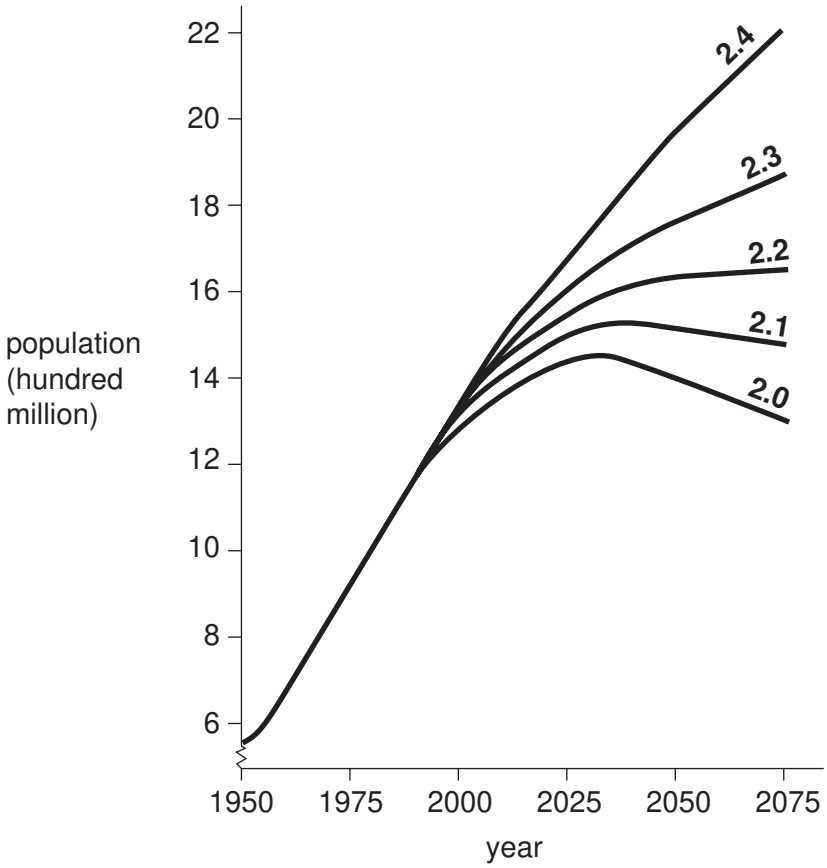

Fig. 6 for Question 9

Projections for China's population based on different fertility rates

Key

2.4 fertility rate

https://xtremepape.rs/

BLANK PAGE

Permission to reproduce items where third-party owned material protected by copyright is included has been sought and cleared where possible. Every reasonable effort has been made by the publisher (UCLES) to trace copyright holders, but if any items requiring clearance have unwittingly been included, the publisher will be pleased to make amends at the earliest possible opportunity.

University of Cambridge International Examinations is part of the Cambridge Assessment Group. Cambridge Assessment is the brand name of University of Cambridge Local Examinations Syndicate (UCLES), which is itself a department of the University of Cambridge.

https://xtremepape.rs/